UNIVERSITY OF CAMBRIDGE INTERNATIONAL EXAMINATIONS
General Certificate of Education Ordinary Level

CHEMISTRY **5070/01**

Paper 1 Multiple Choice

May/June 2005

1 hour

Additional Materials: Multiple Choice Answer Sheet
Soft clean eraser
Soft pencil (type B or HB is recommended)

READ THESE INSTRUCTIONS FIRST

Write in soft pencil.
Do not use staples, paper clips, highlighters, glue or correction fluid.
Write your name, Centre number and candidate number on the answer sheet in the spaces provided unless this has been done for you.

There are **forty** questions on this paper. Answer **all** questions.
For each question there are four possible answers **A**, **B**, **C** and **D**. Choose the **one** you consider correct and record your choice in **soft pencil** on the separate answer sheet.

Read the instructions on the Answer Sheet very carefully.

Each correct answer will score one mark. A mark will not be deducted for a wrong answer.
Any rough working should be done in this booklet.
A copy of the Periodic Table is printed on page 20.

This document consists of **17** printed pages and **3** blank pages.

IB05 06_5070_01/3RP
© UCLES 2005

UNIVERSITY of CAMBRIDGE
International Examinations

[Turn over

https://xtremepape.rs/

1

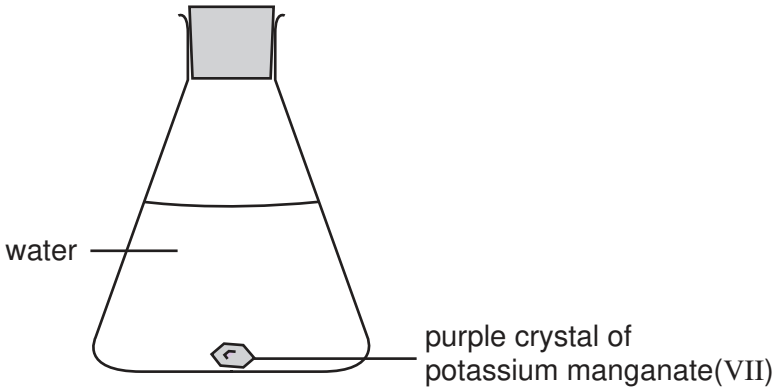

The experiment is set up as shown and left until there is no further change.

What is observed?

A a colourless layer below a purple layer

B a colourless liquid with the purple crystal unchanged

C a purple layer below a colourless layer

D a uniformly purple solution

2 A student adds aqueous sodium hydroxide or aqueous ammonia to aqueous solutions of four different metal compounds.

Which solution contains Zn^{2+} ions?

solution	add a few drops of NaOH(aq)	add excess NaOH(aq)	add a few drops of NH_3(aq)	add excess NH_3(aq)
A	ppt	ppt dissolves	ppt	ppt dissolves
B	ppt	ppt dissolves	ppt	ppt
C	ppt	ppt	no ppt	no ppt
D	no ppt	no ppt	no ppt	no ppt

© UCLES 2005

https://xtremepape.rs/

3

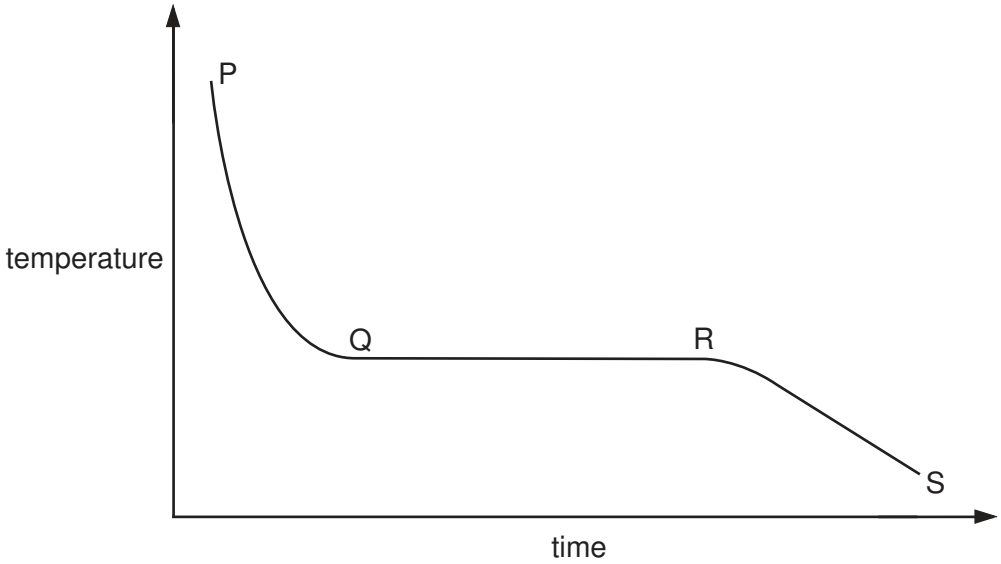

A sample of a pure compound is heated until it is completely molten and the compound is then allowed to cool until it is completely solid again.

The graph shows how the temperature of the compound changes with time.

When are liquid and solid both present?

A P to Q and R to S

B P to Q

C Q to R

D R to S

https://xtremepape.rs/

4

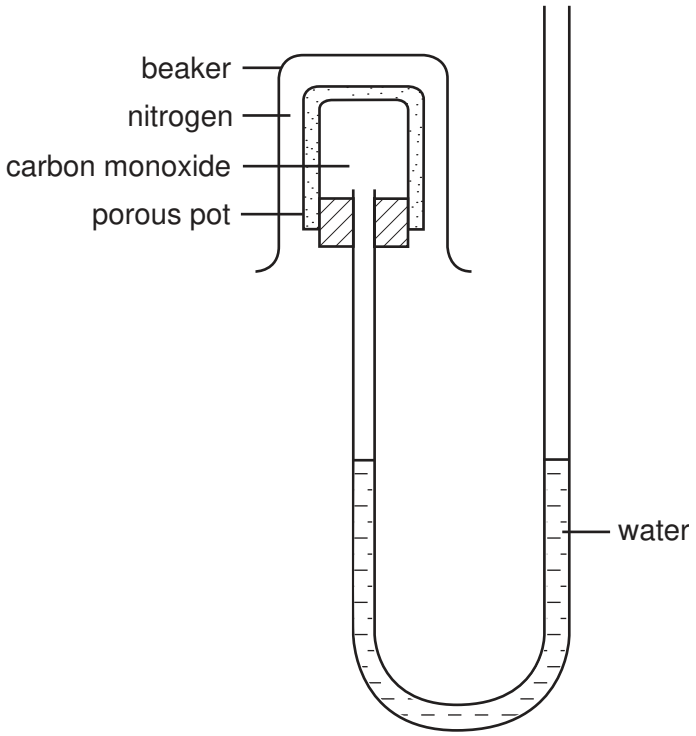

A beaker of nitrogen is inverted over a porous pot containing carbon monoxide as shown.

The water level does not change.

What is the reason for this?

A Both gases are diatomic.

B Nitrogen is an unreactive gas.

C The gas particles are too large to pass through the porous pot.

D The two gases have the same relative molecular mass.

5 Which statement about all the noble gases is correct?

A The number of protons in the atoms equals the number of neutrons.

B Their atoms each have a stable arrangement of electrons.

C Their atoms each have eight electrons in their outer shell.

D They exist as molecules containing two atoms.

6 A substance **Q** conducts electricity both when solid and molten.

What is **Q**?

A an alloy

B a hydrocarbon

C a metal oxide

D a salt

https://xtremepape.rs/

7 The diagrams show the structures of two forms of carbon.

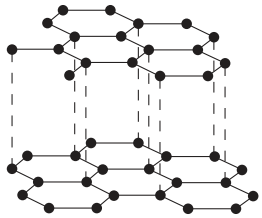

S

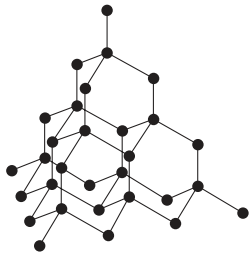

T

Which set of data is correct for these two structures?

	conducts electricity	very hard material	can be used as lubricant
A	T	T	S
B	S	T	S
C	S	S	T
D	T	S	T

8 Substance **X** has a melting point higher than 500 °C. It is insoluble both in water and in organic solvents. It conducts electricity when both solid and molten.

What is **X**?

A copper

B mercury

C poly(ethene)

D sodium chloride

9 How many moles per dm^3 of gaseous carbon dioxide are there if 4.4 g occupies 500 cm^3?

A 0.1 mol / dm^3 **B** 0.2 mol / dm^3 **C** 2.2 mol / dm^3 **D** 8.8 mol / dm^3

10 Which reactions take place during the electrolysis of aqueous copper(II) sulphate with copper electrodes?

	reaction at positive electrode	reaction at negative electrode
A	$Cu^{2+} + 2e^- \rightarrow Cu$	$Cu \rightarrow Cu^{2+} + 2e^-$
B	$4OH^- \rightarrow 2H_2O + O_2 + 4e^-$	$Cu^{2+} + 2e^- \rightarrow Cu$
C	$Cu \rightarrow Cu^{2+} + 2e^-$	$2H^+ + 2e^- \rightarrow H_2$
D	$Cu \rightarrow Cu^{2+} + 2e^-$	$Cu^{2+} + 2e^- \rightarrow Cu$

https://xtremepape.rs/

11 The heat-reflecting shields of some space rockets are gold-plated, using electrolysis.

Which electrodes and electrolyte would be used to gold-plate the heat shield?

	negative electrode	positive electrode	electrolyte
A	carbon	heat shield	gold compound
B	gold	heat shield	copper compound
C	heat shield	carbon	copper compound
D	heat shield	gold	gold compound

12 The reaction $C_2H_4 + 3O_2 \rightarrow 2CO_2 + 2H_2O$ is exothermic because

A more bonds are broken than are formed.

B more bonds are formed than are broken.

C the energy needed to break the bonds is greater than that released on forming new bonds.

D the energy needed to break the bonds is less than that released on forming new bonds.

https://xtremepape.rs/

13 Which reaction profile shows the fastest exothermic reaction?

A

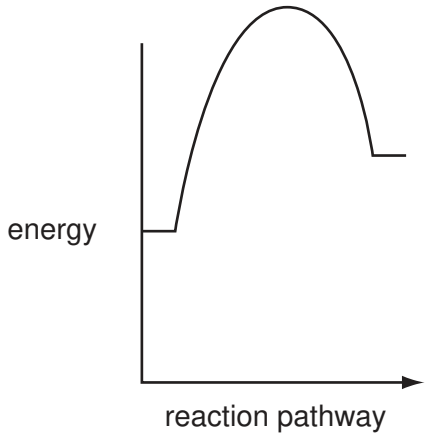

B

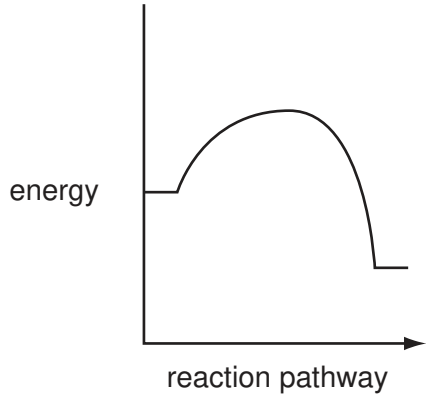

C

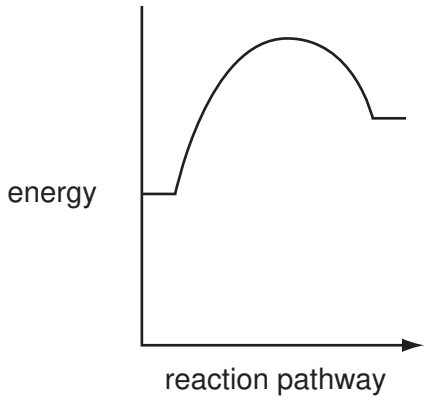

D

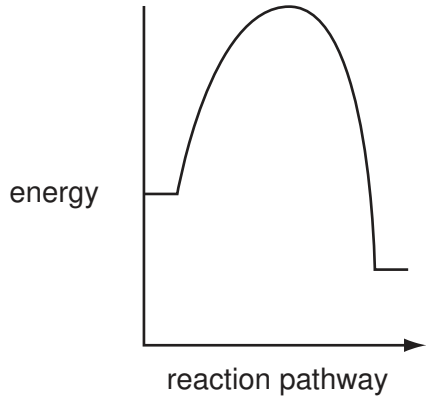

https://xtremepape.rs/

14

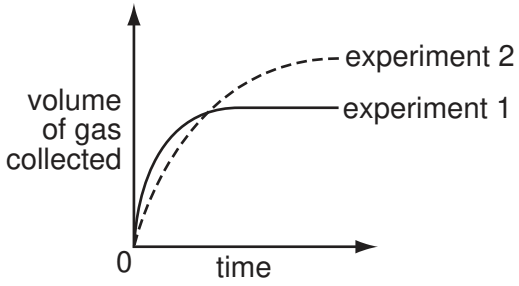

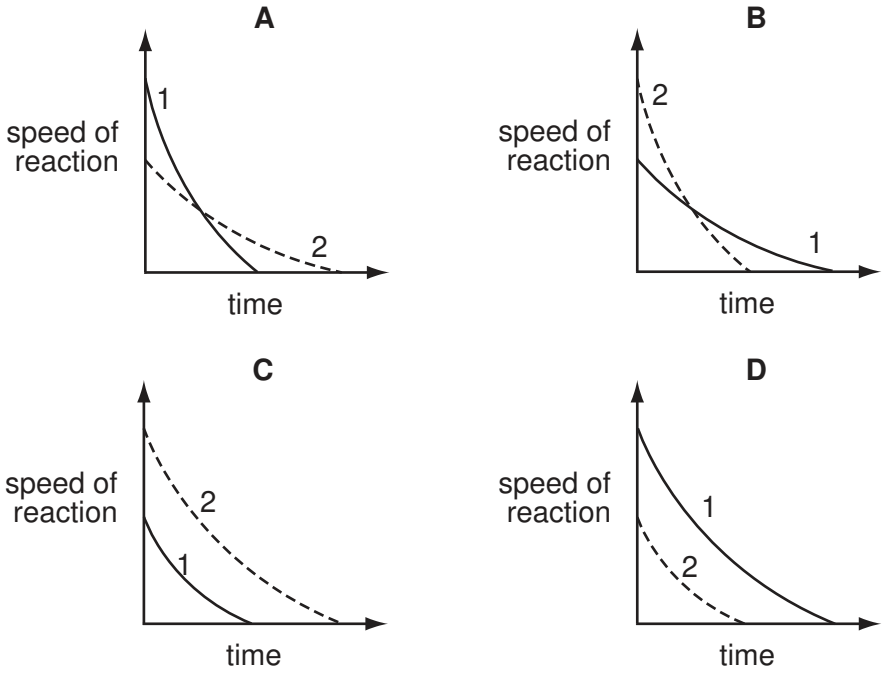

In two separate experiments, a substance is decomposed and the gas evolved is collected.

The graph shows the total volume of gas collected against time for each experiment.

Which graph shows how the speed of reaction varies with time in each experiment?

15 A colourless gas is passed into each of three different solutions. The results are shown in the table.

solution of	potassium iodide	acidified potassium dichromate(VI)	acidified potassium manganate(VII)
result	stays colourless	orange to green	purple to colourless

What is the colourless gas?

A an acid

B an alkali

C an oxidising agent

D a reducing agent

https://xtremepape.rs/

16 Chlorine can be manufactured by using the reversible reaction between hydrogen chloride and oxygen.

$$4HCl(g) + O_2(g) \rightleftharpoons 2H_2O(g) + 2Cl_2(g) \qquad \Delta H \text{ is negative}$$

A mixture in dynamic equilibrium is present at 450 °C.

Which change to the mixture will increase the amount of chlorine at equilibrium?

A adding a catalyst

B adding more $HCl(g)$

C decreasing the pressure

D increasing the temperature

17 Which pair of substances produce a precipitate when their aqueous solutions are mixed?

A sodium chloride and barium nitrate

B sodium nitrate and barium chloride

C sodium nitrate and silver nitrate

D sodium sulphate and barium chloride

18 Which statement about catalysts is correct?

A Catalysts are used in industry to reduce energy costs.

B Catalysts are used up during a reaction.

C Iron is used as a catalyst in the Contact Process.

D Transition metals do not make good catalysts.

19 Element **X** is a solid at room temperature.

It needs one electron per atom to gain the electronic structure of a noble gas.

It is the least reactive element in its group.

What is the element **X**?

A At **B** Cs **C** F **D** Li

https://xtremepape.rs/

20 Elements **X** and **Y** are in Group VII of the Periodic Table.

X is a liquid at room temperature. **Y** is a solid at room temperature.

1 Atoms of **Y** have more protons than atoms of **X**.

2 Molecules of **Y** have more atoms than molecules of **X**.

3 **Y** displaces **X** from aqueous solutions of $\mathbf{X}^-$ ions.

Which statements are correct?

A 1 only

B 2 only

C 3 only

D 1, 2 and 3

21 Metal **M** will displace copper from aqueous copper(II) sulphate solution, but will not displace iron from aqueous iron(II) sulphate solution. **M** is extracted from its oxide by heating the oxide with carbon.

What is the order of reactivity of these four metals?

	least reactive →			most reactive
A	sodium	metal **M**	iron	copper
B	sodium	iron	metal **M**	copper
C	copper	iron	metal **M**	sodium
D	copper	metal **M**	iron	sodium

https://xtremepape.rs/

22

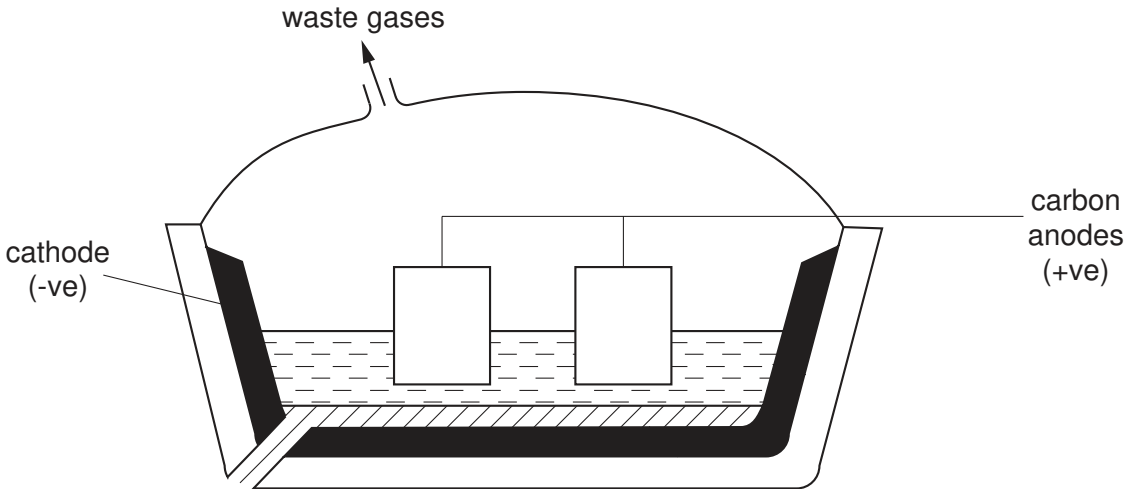

The diagram shows the electrolytic production of aluminium.

What is the physical state of the aluminium oxide and aluminium during this process?

	aluminium oxide	aluminium
A	liquid	liquid
B	liquid	solid
C	solid	liquid
D	solid	solid

23 Aluminium is used to make saucepans because of its apparent lack of reactivity.

Which property of aluminium explains its unreactivity?

A It has a high electrical conductivity.

B It has a low density.

C It has a surface layer of oxide.

D It is in Group III of the Periodic Table.

24 Alloys are usually harder than the metals from which they are made.

Which difference between the metals explains the greater hardness of alloys?

A atomic radii

B densities

C electrical conductivities

D relative atomic masses

https://xtremepape.rs/

25 Which gas **cannot** be removed from the exhaust gases of a petrol powered car by its catalytic converter?

A carbon dioxide

B carbon monoxide

C hydrocarbons

D nitrogen dioxide

26 Which gas, present in pond water, decreases in concentration during eutrophication?

A carbon dioxide

B methane

C nitrogen

D oxygen

27 The results of tests carried out on compound **X** are shown.

test	result
dilute hydrochloric acid added	gas given off which turned limewater cloudy
warm with aqueous sodium hydroxide	gas evolved which turned red litmus blue

What is compound **X**?

A ammonium carbonate

B ammonium nitrate

C calcium carbonate

D calcium nitrate

28 Aluminium sulphate can be obtained as shown in the equation.

$$2Al(OH)_3 + 3H_2SO_4 \rightarrow Al_2(SO_4)_3 + 6H_2O$$

How many moles of sulphuric acid are needed to produce 0.5 mol of aluminium sulphate?

A 0.5 **B** 1.0 **C** 1.5 **D** 3.0

https://xtremepape.rs/

29

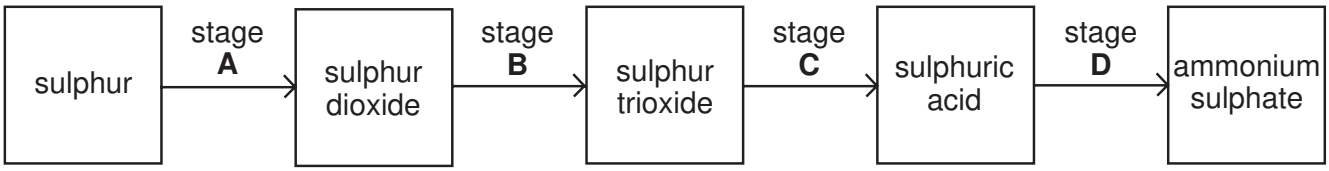

Ammonium sulphate is an important fertiliser.

During which stage in the manufacture of ammonium sulphate does a reaction with water occur?

30 The diagram shows the colours of the indicators, methyl orange and methyl red, at different pH values.

pH	2	3	4	5	6
colour of methyl orange	red		yellow		
colour of methyl red	red				yellow

The table shows the pH of four solutions.

solution	W	X	Y	Z
pH	2	3	5	6

In which solutions will both indicators be yellow?

A W and X **B** X and Y **C** Y and Z **D** Z only

31

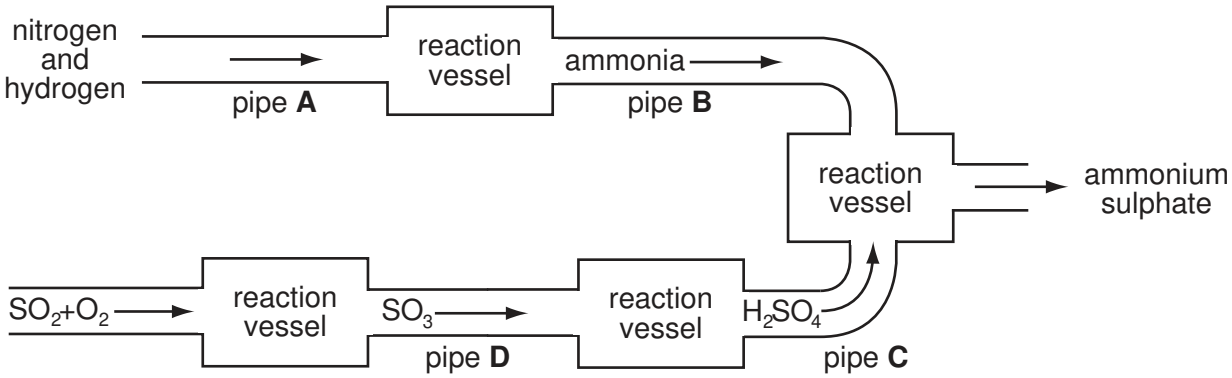

The diagram shows some of the stages in the manufacture of ammonium sulphate.

From which connecting pipe would a major leak most **increase** the pH value of rain?

https://xtremepape.rs/

32

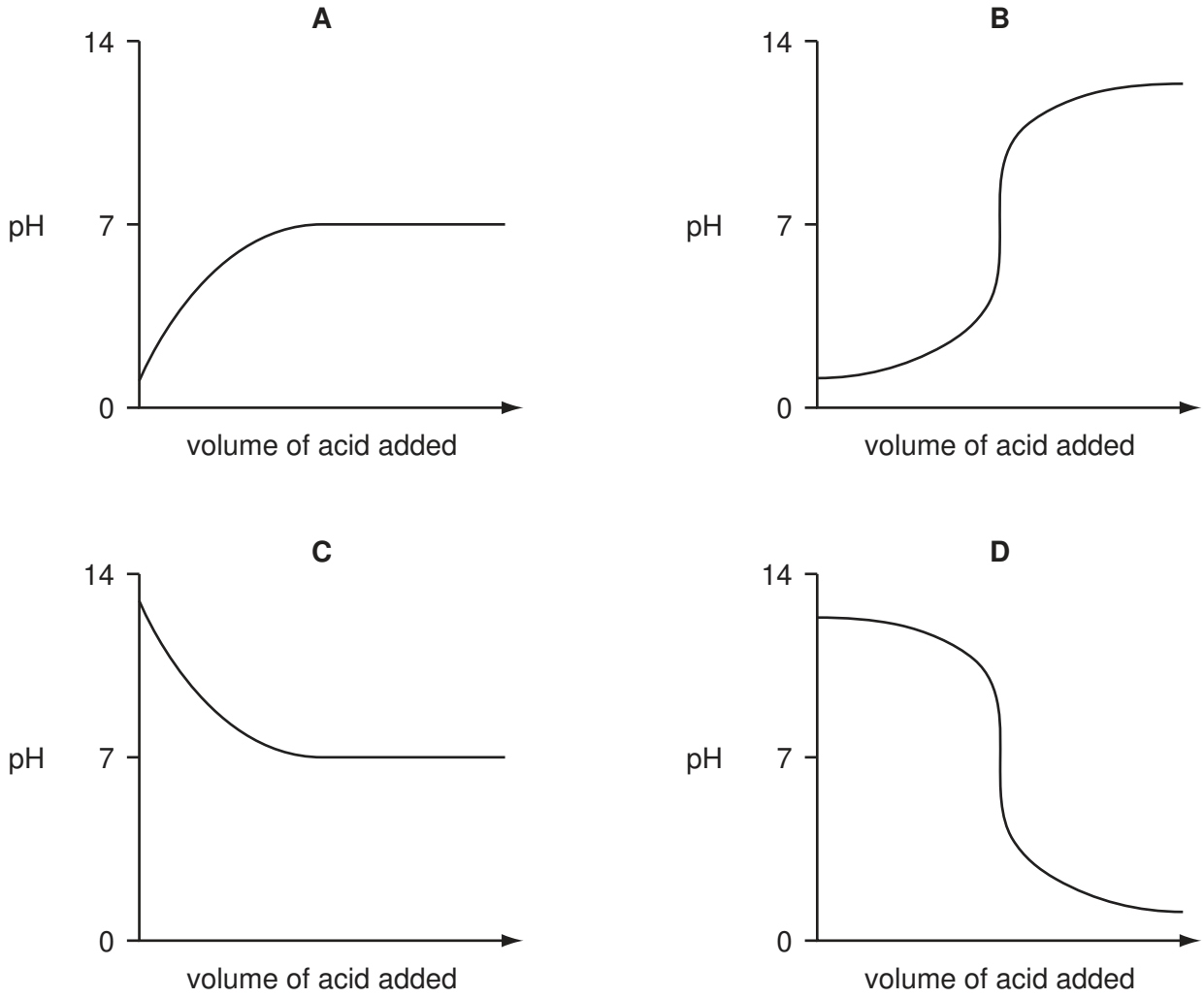

Which graph shows the changes in pH as an excess of hydrochloric acid is added to aqueous sodium hydroxide?

33 Two tests are carried out on a solution of compound **X**.

test	result
add nitric acid followed by aqueous silver nitrate	white precipitate formed
excess aqueous sodium hydroxide added	white precipitate formed that does not re-dissolve

What is compound **X**?

A aluminium chloride

B aluminium sulphate

C calcium chloride

D calcium sulphate

https://xtremepape.rs/

34 Which property of the alkanes does **not** increase as relative molecular mass increases?

A boiling point

B flammability

C melting point

D viscosity

35 What is the structure of the product of the reaction between butene, $CH_3–CH_2–CH=CH_2$, and bromine, Br_2?

A $CH_2Br–CH_2–CH_2–CH_2Br$

B $CH_2Br–CH_2–CHBr–CH_3$

C $CH_3–CHBr–CH_2–CH_2Br$

D $CH_3–CH_2–CHBr–CH_2Br$

36 Which formula represents a compound that will react with sodium carbonate to give off carbon dioxide?

A CH_3OH

B HCO_2CH_3

C CH_3CO_2H

D $CH_3CO_2C_2H_5$

37

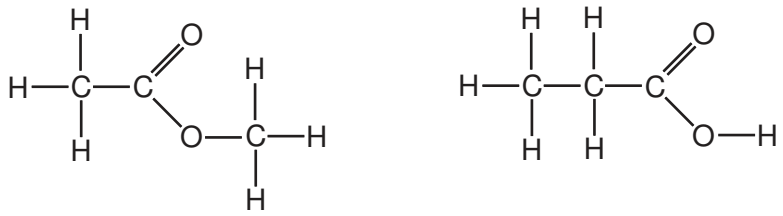

The displayed formulae of two compounds are shown.

What are the similarities and differences between the two compounds?

	similarities	differences
A	molecular formulae	reactions
B	molecular formulae	relative molecular masses
C	structures	molecular formulae
D	structures	relative molecular masses

https://xtremepape.rs/

38 In which of the following are all the compounds members of the same homologous series?

A CH_4 C_2H_6 C_3H_6

B CH_4 C_2H_6 C_3H_8

C C_2H_4 C_3H_6 C_4H_{10}

D C_3H_4 C_3H_6 C_3H_8

39 Which polymer has the empirical formula CH?

A

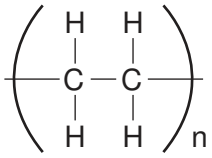

B

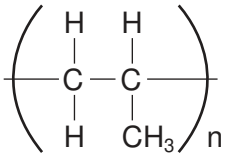

C

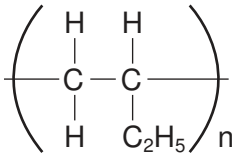

D

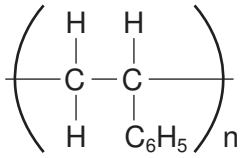

40

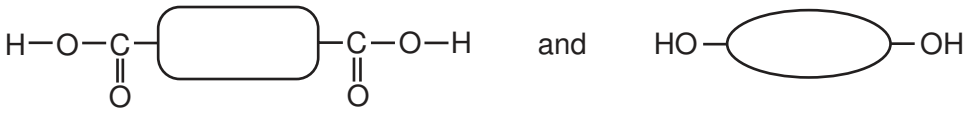

Terylene (a polyester) is made by condensation polymerisation of the two monomers shown.

What is the repeat unit of the polymer?

A

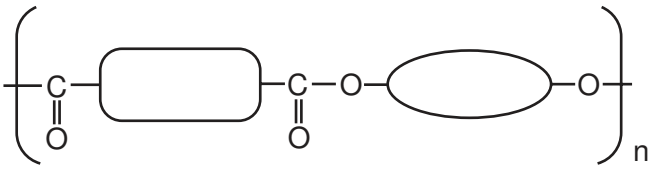

B

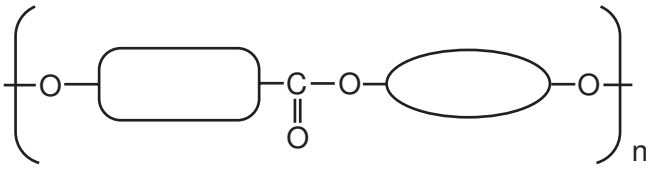

C

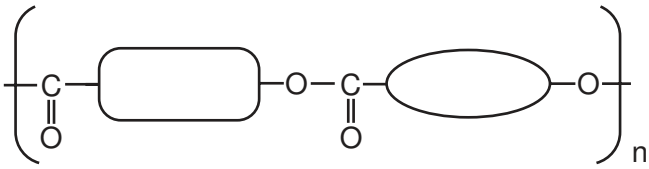

D

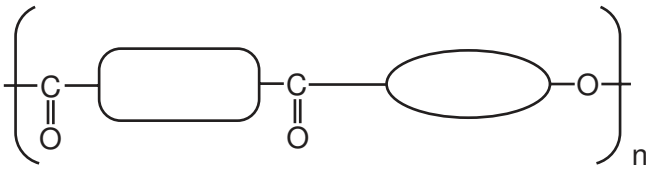

https://xtremepape.rs/

BLANK PAGE

https://xtremepape.rs/

BLANK PAGE

https://xtremepape.rs/

BLANK PAGE

Permission to reproduce items where third-party owned material protected by copyright is included has been sought and cleared where possible. Every reasonable effort has been made by the publisher (UCLES) to trace copyright holders, but if any items requiring clearance have unwittingly been included, the publisher will be pleased to make amends at the earliest possible opportunity.

https://xtremepape.rs/

DATA SHEET
The Periodic Table of the Elements

Group I	Group II											Group III	Group IV	Group V	Group VI	Group VII	Group 0
							1 **H** Hydrogen 1										4 **He** Helium 2
7 **Li** Lithium 3	9 **Be** Beryllium 4											11 **B** Boron 5	12 **C** Carbon 6	14 **N** Nitrogen 7	16 **O** Oxygen 8	19 **F** Fluorine 9	20 **Ne** Neon 10
23 **Na** Sodium 11	24 **Mg** Magnesium 12											27 **Al** Aluminium 13	28 **Si** Silicon 14	31 **P** Phosphorus 15	32 **S** Sulphur 16	35.5 **Cl** Chlorine 17	40 **Ar** Argon 18
39 **K** Potassium 19	40 **Ca** Calcium 20	45 **Sc** Scandium 21	48 **Ti** Titanium 22	51 **V** Vanadium 23	52 **Cr** Chromium 24	55 **Mn** Manganese 25	56 **Fe** Iron 26	59 **Co** Cobalt 27	59 **Ni** Nickel 28	64 **Cu** Copper 29	65 **Zn** Zinc 30	70 **Ga** Gallium 31	73 **Ge** Germanium 32	75 **As** Arsenic 33	79 **Se** Selenium 34	80 **Br** Bromine 35	84 **Kr** Krypton 36
85 **Rb** Rubidium 37	88 **Sr** Strontium 38	89 **Y** Yttrium 39	91 **Zr** Zirconium 40	93 **Nb** Niobium 41	96 **Mo** Molybdenum 42	**Tc** Technetium 43	101 **Ru** Ruthenium 44	103 **Rh** Rhodium 45	106 **Pd** Palladium 46	108 **Ag** Silver 47	112 **Cd** Cadmium 48	115 **In** Indium 49	119 **Sn** Tin 50	122 **Sb** Antimony 51	128 **Te** Tellurium 52	127 **I** Iodine 53	131 **Xe** Xenon 54
133 **Cs** Caesium 55	137 **Ba** Barium 56	139 **La** Lanthanum 57 *	178 **Hf** Hafnium 72	181 **Ta** Tantalum 73	184 **W** Tungsten 74	186 **Re** Rhenium 75	190 **Os** Osmium 76	192 **Ir** Iridium 77	195 **Pt** Platinum 78	197 **Au** Gold 79	201 **Hg** Mercury 80	204 **Tl** Thallium 81	207 **Pb** Lead 82	209 **Bi** Bismuth 83	**Po** Polonium 84	**At** Astatine 85	**Rn** Radon 86
Fr Francium 87	226 **Ra** Radium 88	227 **Ac** Actinium 89															

140 **Ce** Cerium 58	141 **Pr** Praseodymium 59	144 **Nd** Neodymium 60	**Pm** Promethium 61	150 **Sm** Samarium 62	152 **Eu** Europium 63	157 **Gd** Gadolinium 64	159 **Tb** Terbium 65	162 **Dy** Dysprosium 66	165 **Ho** Holmium 67	167 **Er** Erbium 68	169 **Tm** Thulium 69	173 **Yb** Ytterbium 70	175 **Lu** Lutetium 71
232 **Th** Thorium 90	**Pa** Protactinium 91	238 **U** Uranium 92	**Np** Neptunium 93	**Pu** Plutonium 94	**Am** Americium 95	**Cm** Curium 96	**Bk** Berkelium 97	**Cf** Californium 98	**Es** Einsteinium 99	**Fm** Fermium 100	**Md** Mendelevium 101	**No** Nobelium 102	**Lr** Lawrencium 103

*58-71 Lanthanoid series
90-103 Actinoid series

Key

a
X
b

a = relative atomic mass
X = atomic symbol
b = proton (atomic) number

The volume of one mole of any gas is 24 dm^3 at room temperature and pressure (r.t.p.).

University of Cambridge International Examinations is part of the University of Cambridge Local Examinations Syndicate (UCLES), which is itself a department of the University of Cambridge.

© UCLES 2005

https://xtremepape.rs/